# Beregn areal og omkreds af rektangler (4)

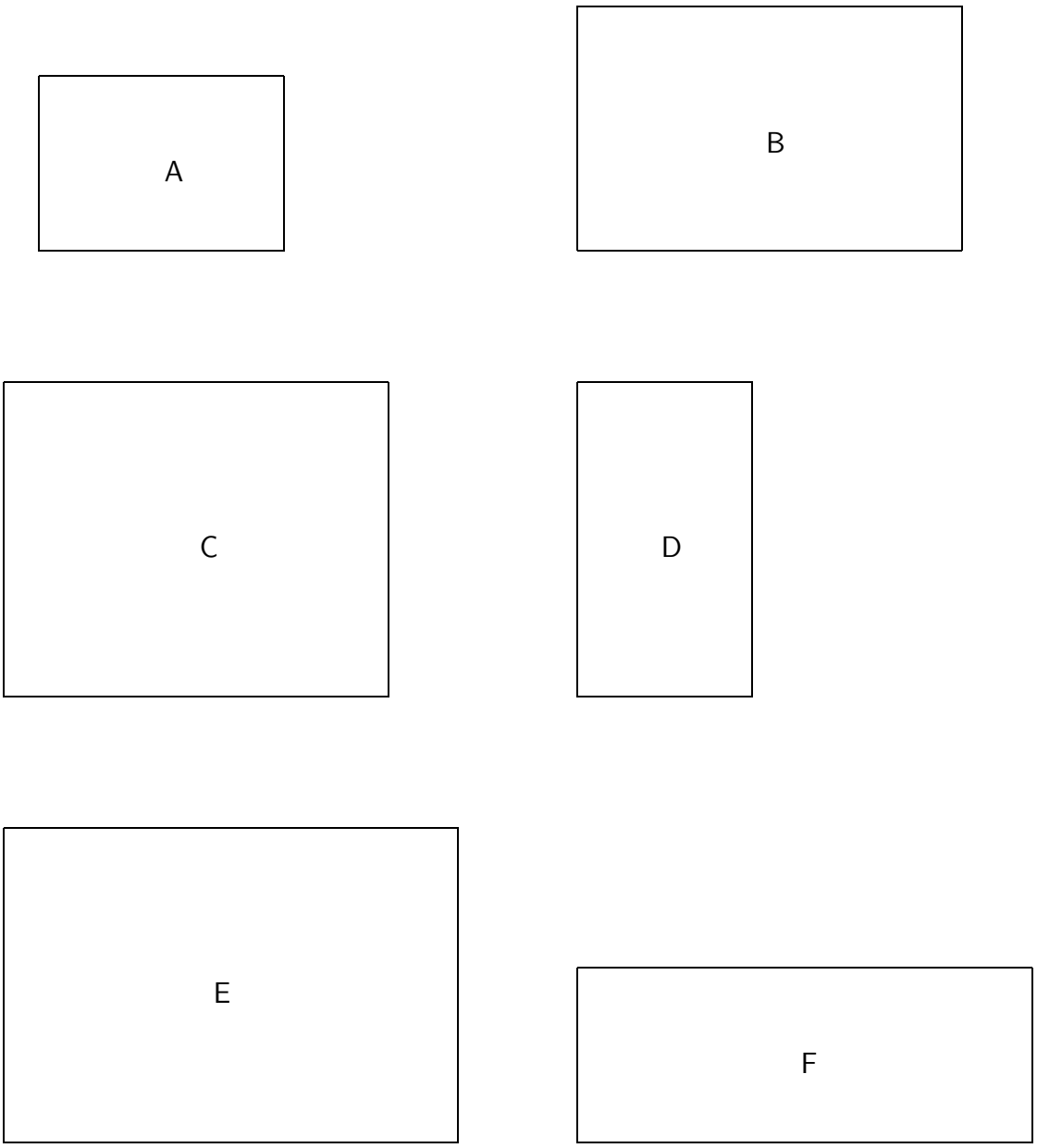

Mål figuren og beregn areal og omkreds

| | A | B | C | D | E | F |
|---|---|---|---|---|---|---|
| Grundlinje | | | | | | |
| Højde | | | | | | |
| Areal i $cm^2$ | | | | | | |
| Omkreds i cm | | | | | | |

Copyright © 2004 www.matematikbogen.dk